Recognise 2D and 3D shapes

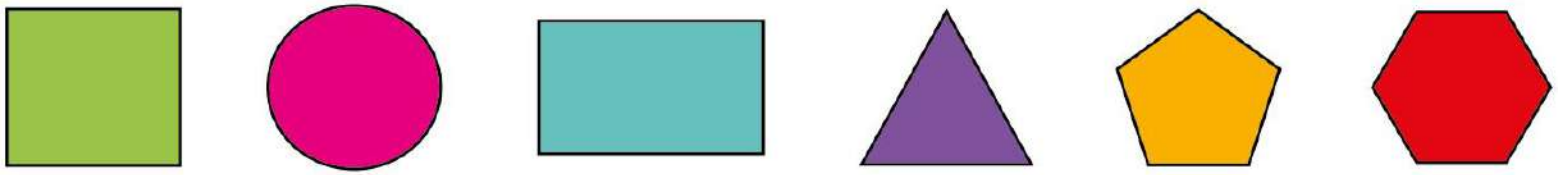

1 Match the shape to its name.

circle	hexagon	pentagon	square	triangle	rectangle

© White Rose Maths 2019

2 Match the shape to its name.

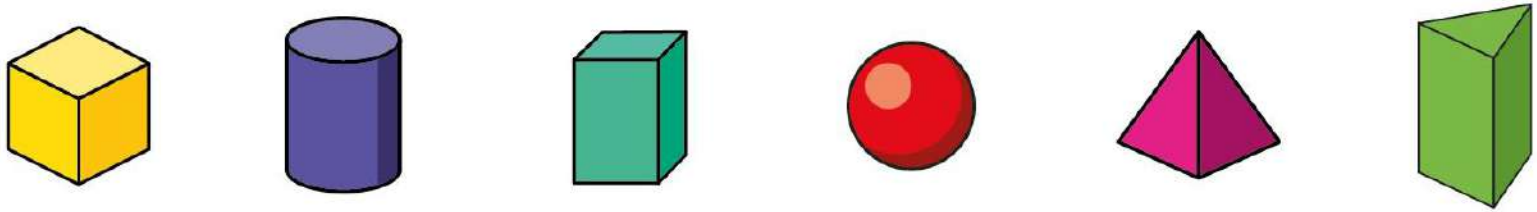

cuboid	triangular prism	cube	pyramid	sphere	cylinder

© White Rose Maths 2019

3

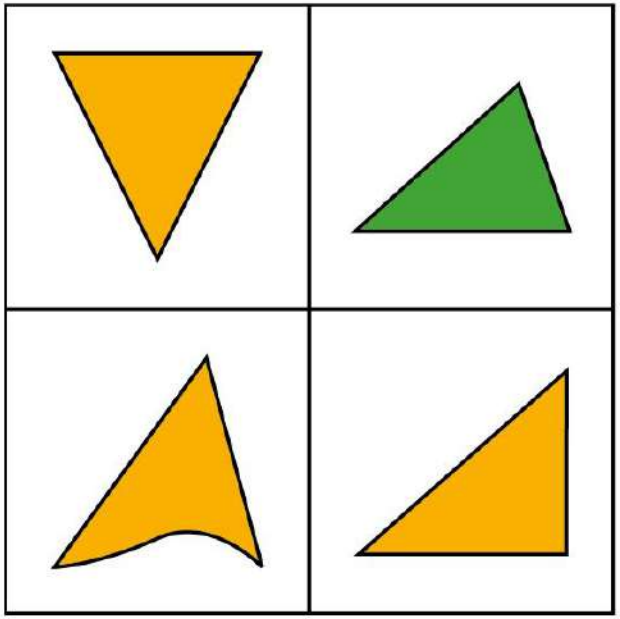

Which shape is the odd one out?
Tick your answer.

Why did you choose this shape?

© White Rose Maths 2019

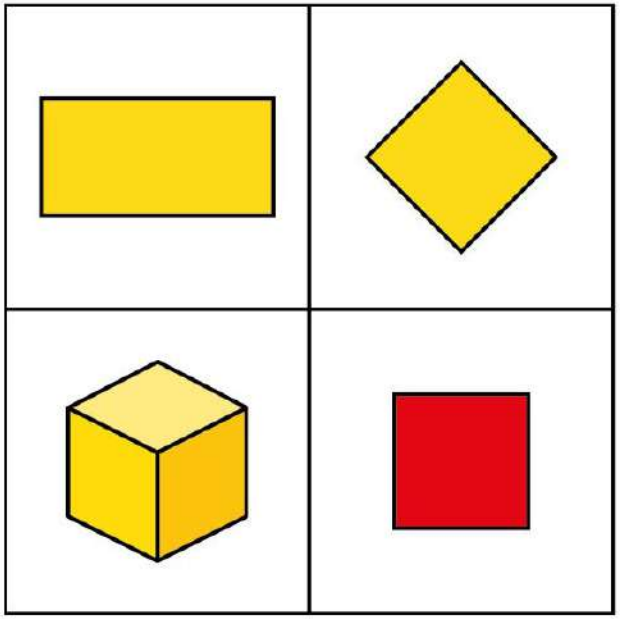

4 Which shape is the odd one out?
Tick your answer.

Compare answers with a partner.

© White Rose Maths 2019

5

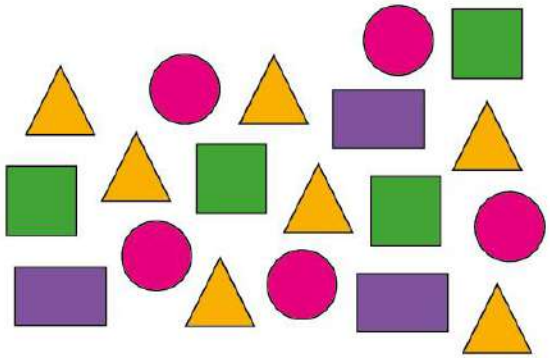

Here are some shapes.

Complete the tally chart to show the number of each shape.

Shape	Tally	Total
triangle		
circle		
square		
rectangle		

Work with a partner.

Find shapes around your classroom and complete your own tally chart.

© White Rose Maths 2019

True or False?

Recognise 2-D and 3-D shapes

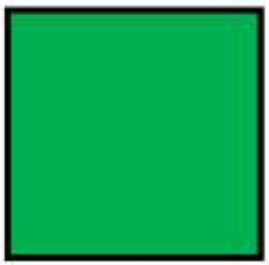

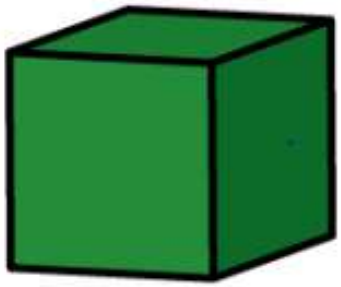

These shapes are both squares.

White Rose Maths

False

A square is a 2-D shape.
A cube is a 3-D shape, the faces of a cube are squares.

What shapes can you find in your home

How many can you find?