Maths Worksheet 2 for Lesson2 - Telling the time to half past the hour

What's the time?

Draw hands on the clocks to show the time. Remember to draw a short hand to show hours and a long hand to show minutes. Try to point the hands as accurately as you can.

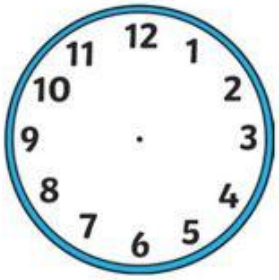

half past 2

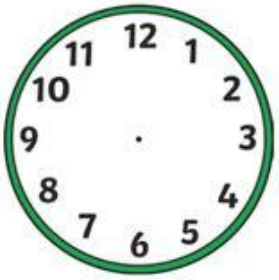

half past 5

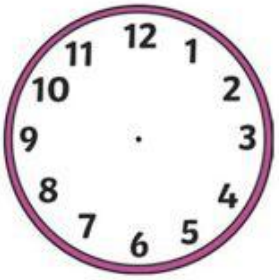

half past 10

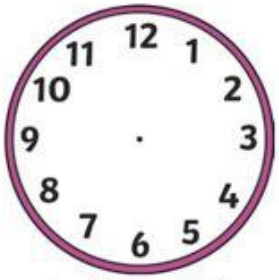

half past 8

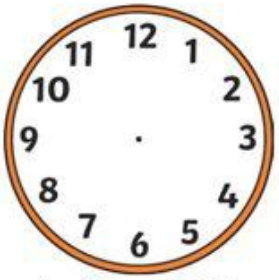

half past 12

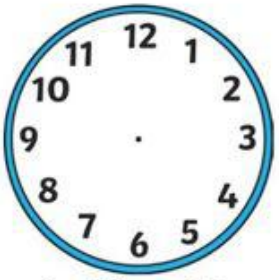

half past 3

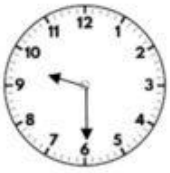

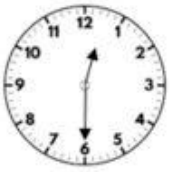

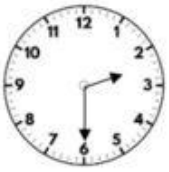

Match the times to the clocks.

Half past twelve

Half past 2

Half past nine

Complete the times.

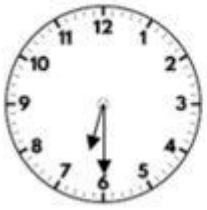

The time is half past ___

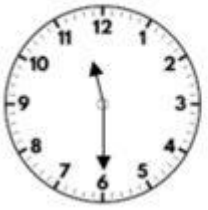

The time is half past ___

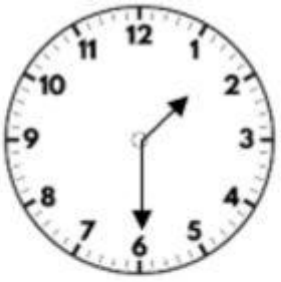

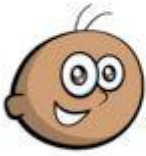

Tommy

The time is 6 past 1

Can you spot Tommy's mistake?

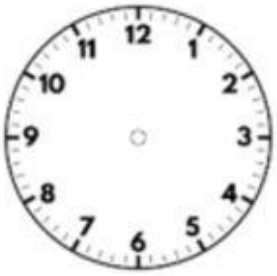

Read the instructions and draw the hands on the clock.

- The minute hand is pointing at the six.
- The hour hand is half way between 10 and 11

What time is it?